THE E-LEARN EXAMINATIONS BOARD

PRE NATIONAL MOCK 2024

SET ONE / FOUR

SOCIAL STUDIES WITH RELIGIOUS EDUCATION

GUIDE

Time Allowed: 2 hours 15 minutes

Index No.	EMIS No..						Personal No..		

COMPILED: TR. BWIRE SAMUEL 0775763099

TR. WANGANGA JOSHUA **07**80881844

Read the following instructions carefully:

1. Do not forget to write your **school** or **district name** on the paper..
2. This paper has two sections: **A** and **B**.. Section **A** has **40** questions and section **B**has **15** questions.. The paper has **12** printed pages..
3. Answer **all** questions.. **All** working for both sections **A** and **B** must be shown in the spaces provided..
4. **All** answers **must** be written using a **blue**or **black** ball point pen or ink.. Any work written in pencil will **not** be marked..
5. Unnecessary **changes** in your work and handwriting that cannot be read easily may lead to **loss of marks**..
6. Do not fill anything in the table indicated:**"For Examiners' use only"** and boxesinside the question paper

FOR EXAMINERS' USE ONLY		
Qn. No.	**MARKS**	**EXR'S NO..**
1 – 10		
11 – 20		
21 – 30		
31 – 40		
41 – 43		
44 – 46		
47 – 49		
50 – 52		
53 – 55		
TOTAL		

©2024 e-Learn Examinations Board 0708-438054 / 0780-438054

SECTION A: 40 MARKS

Questions **1** to **40** carry **one** mark each.

1. Why is the equator marked 0^0?

   ✓ **The Equator is the starting point for all latitude readings.**

2. What tittle is given to the highest civil servant in a ministry?

   ✓ **Permanent secretary**

3. How does disrespecting of elders lead to child abuse?

   ✓ **Disrespecting elders may lead to child neglect.**
   ✓ **Disrespecting elders may lead to corporal punishments.**

4. Write **one** way culture promotes social development.

   ✓ **It promotes morals among people.**
   ✓ **It promotes unity and cooperation among people.**

5. State **one** way man can use land to earn a living.

   ✓ **Land is used for grazing animals.**
   ✓ **Land is used as a mining ground.**
   ✓ **Land is sold to get money.**
   ✓ **Land is used for crop growing.**
   ✓ **Land is used for construction of houses, markets, roads etc.**

6. How does bush burning lead to environmental degradation?

   ✓ **It leaves the land bare exposing it to agents of soil erosion**

7. Which factor of climate affects human settlement.

   ✓ **Rainfall**

8. State **one** way the legislature promotes the work of the judiciary.

   ✓ **The legislature makes laws used by the judiciary to punish law breakers**

9. Emma who lives in Accra found out that it was 4:00pm in East Africa, what time was it in Accra?

✓ **East Africa lies 45^0 E of the prime meridian**

Every 15^0 E of the prime meridian adds an hour.

45^0 = 3 hours

4 : 00pm
-3 00hrs
1: 00pm **Therefore, it was 1:00pm in Accra**

10. Mention the newly created landlocked country which is a member of the East African community.

✓ **South Sudan**

11. Name the strip of water which join the Mediterranean Sea to Red sea.

✓ **Suez Canal**

12. Give **one** danger of living near a stone quarry.

✓ **It exposes you to noise pollution.**
✓ **Accidents caused by collapse of quarries.**
✓ **Regular breaking of rocks may damage nearby buildings.**
✓ **Heavy traffic caused by trucks transporting stones.**

13. Write **one** factor that makes it difficult to extend hydroelectricity to Kalangala District.

✓ **Due to high costs of fixing electricity poles in water.**

Study the diagram below and answer questions **14** and **15**.

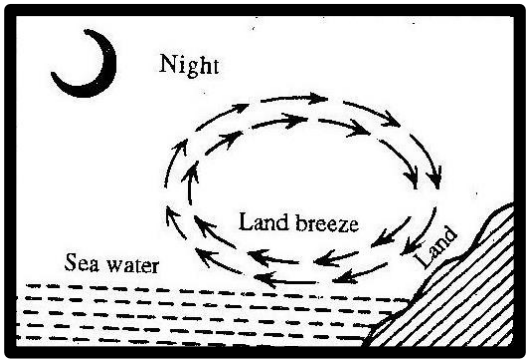

14. Name the type of breeze shown above.

✓ **Land breeze**

15. How does temperature differences contribute to the above type of breeze?

- ✓ **Warm air on the sea is replaced by the cooler air from land leading to a land breeze.**

16. Which bank is jointly owned by members of the East African Community?

- ✓ **East African Development Bank(EADB)**

17. How did Assimilation policy negatively affect the people of Senegal?

- ✓ **The natives of Senegal lost their culture and identity.**

18. What term is used to describe the temperate grasslands of south Africa?

- ✓ **Highveld**

19. State **one** way the government can promote the tourism industry.

- ✓ **Constructing better roads // Promoting better security.**
- ✓ **Advertising tourism industry // Building better hotels and lodges**
- ✓ **Preserving over culture // Enforcing strict laws against poaching**
- ✓ **Providing enough security to tourists.**

20. Why did it take time for Arabs to spread Islamic religion at the coast?

- ✓ **The Arabs were more interested in trade than spreading Islam.**
- ✓ **There were few Muslim preachers in East Africa.**
- ✓ **The Africans hated the Arabs for being slave traders.**
- ✓ **Arabic language was too difficult to be understood by the people of East Africa.**
- ✓ **The Africans feared some Islamic practices such as circumcision, fasting etc.**

21. How do slippery roads make transport difficult?

- ✓ **Slippery roads may lead to road accidents.**

22. Who was the first non-executive president of Uganda?

- ✓ **Sir Edward Muteesa II**

23. Which water passage separates Africa from Europe?

✓ **Strait of Gibraltar.**

24. State **one** way a distributary affects the volume of water in a river.

✓ **A distributary reduces the volume of water from the main river.**

25. Which discovery enabled man to live a settled life?

✓ **The discovery of farming.**

Study the diagram below and answer questions **26** and **27.**

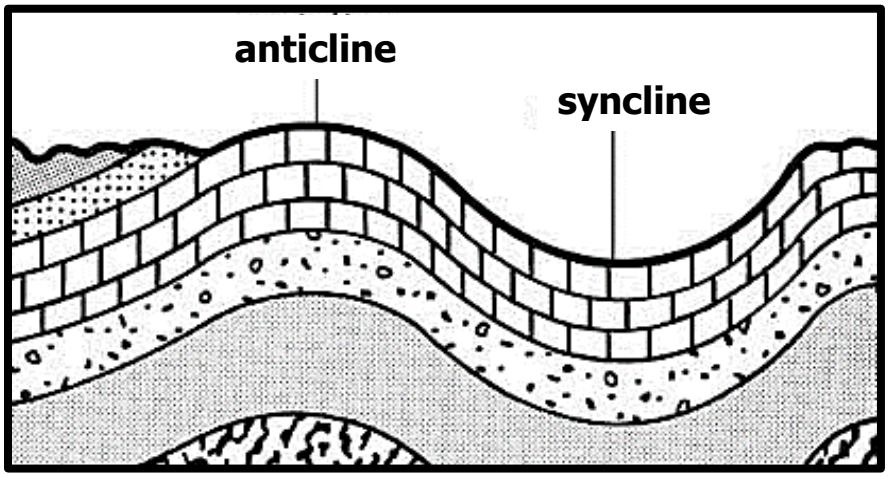

26. By what process was the above feature formed?

✓ **Folding**

27. Name **one** mountain in Africa that was formed by the process named in **26** above.

✓ **Atlas Mountains // Cape ranges**

28. Write **one** reason why a camel is referred to as **the ship of the desert**.

✓ **A camel is the major means of transport in deserts**

29. How does a waterfall promote the growth of industries?

✓ **Dams are constructed on waterfalls to generate hydroelectricity.**

30. Name the largest inland slave market in East Africa.

- ✓ **Tabora**

31. Who signed the 1900 Buganda agreement on behalf of Buganda Kingdom?

- ✓ **Sir Apollo Kaggwa**

32. Give **one** reason why the Sudanese soldiers staged a mutiny.

- ✓ **They were underpaid // They were underfed.**
- ✓ **They wanted their living conditions to be improved.**

33. Which event took place on 9th October 1962 in Uganda.

- ✓ **Uganda got her independence.**

34. Write **one** characteristic of convectional rainfall?

- ✓ **It is mainly received in the afternoon.**
- ✓ **It is usually accompanied by lightning and thunder.**
- ✓ **It is mostly received in areas that experience a lot of evaporation and transpiration.**

35. A part from block mountains, write **one** other feature that can be formed as a result of faulting.

- ✓ **Rift valley lakes // rift valley**

For each of the questions **36** to **40**, answer **EITHER** the Christian **OR** Islamic question but not both. **No mark** will be awarded to a candidate who attempts both alternatives in a **particular number**.

36. **EITHER:**

How did the follower of Jesus Christ who betrayed him meet his death?

- ✓ **He committed suicide.**

OR:

Why did prophet Muhammad(PBUH) move from Mecca to Medina?

- ✓ **To escape persecution // to save his life**

37. **EITHER:**

How was the creation of man different from other creatures?

- ✓ **Adam was created in Gods image unlike other creatures.**
- ✓ **Adam was created in Gods image unlike other creatures.**

OR:

How was the creation of man different from other creatures?

- ✓ **Man was created with Allah's hands while other creatures were created by Allah's words.**

38. **EITHER:**

Mention **one** thing a Christian can give to God the Father for appreciation.

- ✓ **Tithe // offering** ***ACCEPT SPECIFIC ANSWERS like: money, birds, food, clothes, animals etc.***

OR:

Mention **one** thing a Muslim can give to Allah for appreciation.

- ✓ ***Zakat*** ***ACCEPT SPECIFIC ANSWERS like in*** **EITHER** ***above.***

39. **EITHER:**

State **one** reason why Christians marry.

- ✓ **To have children // For companionship // To express love**
- ✓ **To sexual desires // For security // For prestige**

OR:
Give **one** reason why Muslims marry.

- ✓ **To have children // For companionship // To express love**
- ✓ **To sexual desires // For security // For prestige**

40. **EITHER:**

What term refers to giving of alms in Christianity?

- ✓ **Offerings / offerings**

OR:
Name the group of people who qualify to pay Zakat.

- ✓ **The rich Muslims**

SECTION B: 60 MARKS

Questions **41** to **55** carry four marks each.

41.

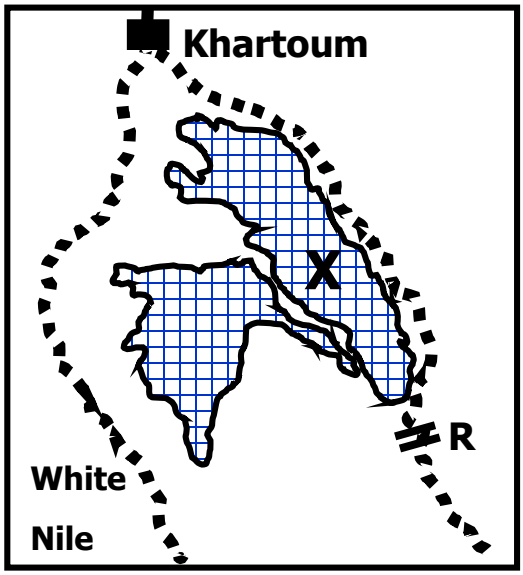

Study the sketch map below and answer the questions that follow.

(a) Name the dam marked **R**

✓ **Sennar dam**

(b) Which part of the Nile is the main source of water for the above scheme?

✓ **The Blue Nile**

(c) Use letter **X** to mark the area where cotton is mainly grown on the above scheme

DONE

(d) Write **one** factors that contributed to the establishment of the above scheme.

- ✓ **Presence of the Blue Nile which supplies water for irrigation.**
- ✓ **Availability of a large sparsely populated land.**
- ✓ **Availability of capital from the government.**
- ✓ **Availability of gently sloping land which favours agricultural mechanisation and the use of gravity flow method of irrigation.**
- ✓ **Availability of both skilled and unskilled labour force.**

42. (a) Who is a citizen?

- ✓ **Is a person with the legal right of belonging to a particular country.**

(b) State **two** ways one can acquire citizenship in Uganda.

- ✓ **Through birth // through descent // through naturalization.**
- ✓ **Through registration // through adoption.**

(c) Write **one** factor that can lead to loss of citizenship in Uganda.

- ✓ **By spying against your country.**
- ✓ **By joining the army of an enemy country to fight Uganda.**
- ✓ **If one's citizenship was acquired unlawfully/ by fraud.**
- ✓ **By denouncing the citizenship.**

43. (a) Who is an enumerator?

- ✓ **Is a trained person who collects information about people in the country during the census.**

(b) Mention any **two** information collected during population census.

- ✓ **Age of the family members.**
- ✓ **Number of children produced by the couple.**
- ✓ **Type of housing in a home stead.**
- ✓ **Sex of the family members.**
- ✓ **Religious status of the family members.**
- ✓ **Occupation of the people in a family.**
- ✓ **Level of education of the family members.**

Reject: Birth rates /death rates

(c) Name the body responsible for conducting population census.

- ✓ **Uganda Bureau of Statistics (UBOS).**

44. (a) Give **two** reasons why it's important for landlocked countries to unite.

- ✓ **To ease movement of their goods across borders.**
- ✓ **To eliminate trade barriers amongst themselves.**

(b) Mention **one** economic bloc that unites countries in Southern Africa.

- ✓ **Southern African Development Community (SADC)**

(c) Name the military wing responsible for maintaining peace in **ECOWAS** member states.

- ✓ **Economic Community of West African States Monitoring Group (ECOMOG)**

45. (a) Why was slave trade regarded as evil against mankind?

- ✓ **Depopulation of Africa // Separation of families .**
- ✓ **Famine // Human suffering // Displacement of people.**
- ✓ **Death of people // Hatred among people.**
- ✓ **Loss of African Culture.**

(b) How did the Dr. David Livingstone contribute to the abolition of slave trade in East Africa.

- ✓ **Hewrote reports about the evils of slave trade to his home government.**

(c) Mention **two** treaties that were signed to stop slave trade in East Africa.

- ✓ **Moresby treaty // Frere treaty // Hammerton treaty**

46. (a) Name the winds responsible for the Mediterranean climate at the extreme north of Africa.

- ✓ **Westerly winds**

(b) Write **two** factors that favour the growing of citrus fruits.

- ✓ **Presence of rainfall to support fruit growing**
- ✓ **Warm temperatures**

(c) Mention **one** example of citrus fruits.

- ✓ **Oranges // Lemons // Apples // Oats // Barely // Pineapples**
- ✓ **Grapes // Passion fruits // Strawberries //Mangoes //Dates**

47. Match the information in list **A** to that in **B**.

Grace Ibingira	designed the coat of arms
George W. Kakoma	designed the independence monument
Paul Mukasa	designed the Uganda flag
Gregory Maloba	composed the Uganda national Anthem

Grace Ibingira - **designed the Uganda flag**

George W. Kakoma - **composed the Uganda national Anthem**

Paul Mukasa - **designed the coat of arms**

Gregory Maloba - **designed the independence monument**

48. (a) Write **two** sources of history.

- ✓ **Oral traditions // Written history**
- ✓ **Linguistics //Anthropology // Archaeology**

(b) Why is Dr. Louis Leakey remembered in the history of East Africa?

- ✓ **Dr. Louis Leakey discovered the oldest skull of man at Olduvai Gorge.**

(c) How did iron smelting improve early man's life?

- ✓ **It has enabled man to make better tools for farming.**
- ✓ **This increased food production.**
- ✓ **It has enabled early man make better weapons for defence.**
- ✓ **It has helped man to make better means of transport.**
- ✓ **It has enabled early man to make better fishing tools.**

Study the diagram below and answer the questions that follow.

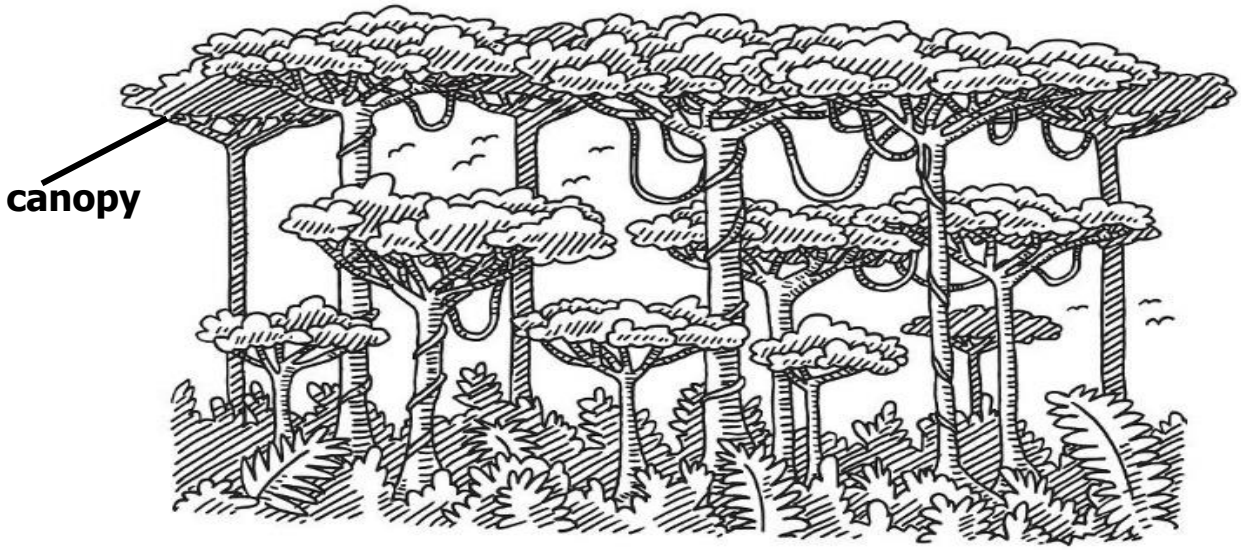

49. (a) Which vegetation zone has the above characteristic?

- ✓ **Equatorial climate**

(b) Mention **two** types of tree species that grow in the above vegetation zone.

- ✓ **Mahogany // African walnut // Ebony // Teak // Green heart**
- ✓ **Rose wood // Mvule trees**

(c) Name the type of trees that shed their leaves during the dry season.

- ✓ **Deciduous trees**

50. (a) Which mineral is mined in Williamson mine – Shinyanga in Tanzania?

- ✓ **Diamonds**

(b) Why is mining called an industry?

- ✓ **It generates income. // It creates job opportunities to people.**

(c) State **two** problems faced by the mining industry.

- ✓ **Shortage of capital.**
- ✓ **Low levels of technology.**
- ✓ **Shortage of skilled labour force.**
- ✓ **Unreliable power supply.**
- ✓ **Mineral exhaustion in some areas.**
- ✓ **Poor transport network in different parts of Africa.**

For each of the questions **51** to **55**, answer **EITHER** the Christian **OR** Islamic question but not both. **No mark** will be awarded to a candidate who attempts both alternatives in a **particular number**.

EITHER:

51. (a) Mention **two** books in the bible which were written by Moses.

- ✓ **Genesis // Exodus// Leviticus // Numbers // Deuteronomy**

(b) Write **two** ways through which Christians show respect to the Bible.

- ✓ **Reading and applying scriptures in our daily life.**
- ✓ **Keeping it in a clean place.**
- ✓ **Not tearing papers out of it.**

OR:

(a) Apart from the Quran, name other **two** books in Islam.

- ✓ **Zabur //Tauret // Injir**

(b) State **two** ways Muslims show respect to the Qur'an.

- ✓ **Reading and applying scriptures in our daily life.**
- ✓ **Keeping it in a clean place.**
- ✓ **Not tearing papers out of it.**

EITHER:

52. (a) How do we call the followers of Jesus Christ?

- ✓ **Disciples**

(b) Which follower:

(i) denied Jesus Christ three times - **Simon Peter**

(ii) replaced Judas Iscariot - **Matthias**

(c) Why was Jesus Christ betrayed by **one** of his followers?

- ✓ **To fulfil the scripture**
- ✓ **Judas Iscariot wanted to get money.**

OR:

(a) Name **two** of the caliphs of Prophet Muhamad (PBUH).

- ✓ **Abubakar // Umar // Uthman**

(b) Write **two** ways the people of Mecca reacted towards the teaching of Prophet Muhamad (PBUH).

- ✓ **The prophet was called liar/mad/witch**
- ✓ **They hated him / they did not love his teaching**

EITHER:

53. (a) Mention **two** Christian relief organisations operating in Uganda.

- ✓ **Uganda Women's Effort to save Orphans. (UWESO)**
- ✓ **The AIDS support organisation (TASO)**
- ✓ **World Vision International**
- ✓ **Adventist Development Relief Agency (ADRA)**
- ✓ **Cooperative for Assistance and Relief Everywhere (CARE)**

(b) State **two** ways the above mentioned relief organizations have contributed to the economic development of Uganda.

- ✓ **They sponsor children and student education**
- ✓ **They have built schools, hospitals**
- ✓ **They provide employment opportunities to people**.

OR:

(a) Mention **two** Islamic organisations operating in Uganda.

- ✓ **Uganda Muslim Supreme Council.(UMSC)**
- ✓ **Uganda Muslim Education Association (UMEA)**
- ✓ **Muslim Initiative for Rural Education in Uganda(MIRDU)**

(b) State **two** ways the above mentioned organizations have contributed to the economic development of Uganda.

- ✓ **They sponsor children and student education**
- ✓ **They have built schools, hospitals etc.**
- ✓ **They provide employment opportunities to people**.

EITHER:

54. (a) Why do Christians fear death?

- ✓ **They don't know where they are going after death.**
- ✓ **They fear to leave their loved ones**
- ✓ **They are sinners**

(b) Where will the righteous people go after judgement day?

- ✓ **Heaven // Paradise**

(c) Mention **two** events that will take place on the day of judgement.

- ✓ **The angel will blow a trumpet**
- ✓ **The dead will come back to life**
- ✓ **Human justification before God**

OR:

(a) Why do Muslims fear death?

- ✓ **Death is abrupt // Muslims fear the day of recompense.**
- ✓ **They fear to leave their loved ones**
- ✓ **They fear facing questions in the grave.**

(b) Where will the righteous people go after judgement?

- ✓ **Jannah**

(c) Mention **two** events that will take place on the day of judgement.

- ✓ **The earth will be shaken with its earthquake.**
- ✓ **The dead will come back to life**
- ✓ **The blowing of the trumpet**

FOR BOTH:

55. (a) State **two** causes of misunderstandings in the community.

- ✓ **Adultery//Backbiting//False accusations//Telling lies //Greed**

(b) Mention **two** traditional ways of reconciling with others.

- ✓ **Arbitration // Apologising**
- ✓ **Paying fines // Asking for forgiveness**
- ✓ **Sharing a meal**

END