SIBLA EDUCATIONAL CONSULTANCY (SEC)–KAMPALA (FORMERLY GLOBE)

PRIMARY TWO
BEGINNING OF TERM I EXAMINATION 2025
LITERACY 1B: SOCIAL STUDIES

My name is _____.

My school is_____.

My class is _____.

(2 marks each)

1. How many colours do the traffic lights have?

_____

2. State the role of a headteacher at school.

_____

3.

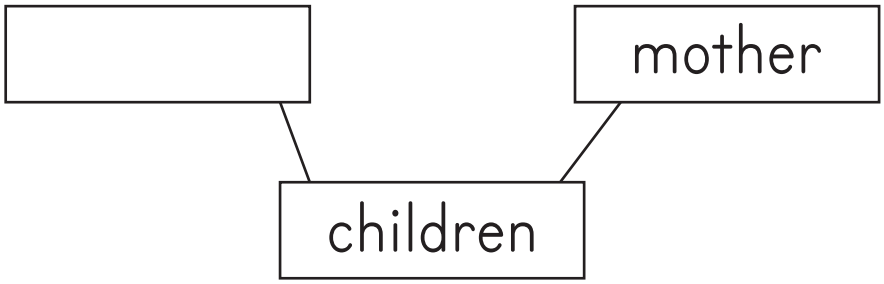

Complete the family tree below.

4. Write down **two** things made from banana fibres.

i) _____ ii) _____

5. In which season do farmers harvest their crops?

_____

6. How is a donkey useful to people at home?

_____

7. Name **two** things found in the bathroom.

i) _____ ii) _____

8. List down any **two** things got from clay.

i) _____ ii) _____

9. Write down these activities done at school.

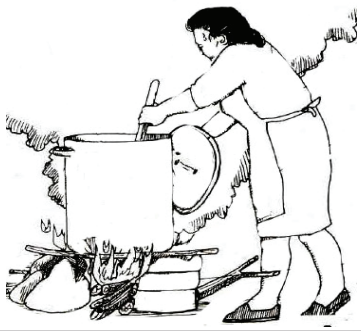	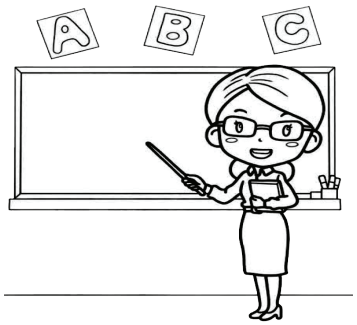	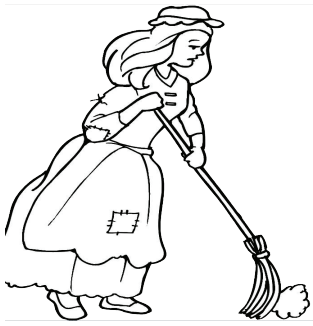

10. a) What do we call the act of living in harmony with others? _____

b) Mention any **two** tools used to keep peace and security.

i) _____ ii) _____

11. Match the materials to their sources.

sand	quary
timber	factory
stones	lake
cement	forest

12. a) Write down **two** groups of people who put on uniforms.

i) _____ ii) _____

b) Why do schoolchildren put on school uniforms?

_____

13. a) Write down **two** types of transport.

i) _____ ii) _____

b) Mention **one** means of road transport.

_____

14. a) What is the main natural source of water?

_____

b) Write down **two** items used to collect rain water.

i) _____ ii) _____

c) Name **one** place where rain water goes.

_____

15. a) What do we call the sending and receiving of messages? _____

b) Name the means of communication used by a timekeeper at school.

_____

c) Give **one** way people misuse phones.

_____

d) Draw this cultural item in communication.

drum

16. Circle the symbols of a school.

book motto badge ruler signpost

17.a) Write down **two** examples of wild animals.

i) _____ ii) _____

b) Mention **one** place where we find wild animals.

_____ (home, zoo)

18.a) State the use of these things to pupils in class.

i) pencil _____

ii) desk _____

b) Mention **one** play object at school.

_____

19. Write "True" or "False".

a) A cow gives us eggs. _____

b) Mother cares for children at home. _____

c) We use a basket to fetch water. _____

20. Answer these questions correctly:

a) Who sells meat at the market?

_____

b) What does a carpenter do?

_____

c) Who repairs our vehicles in a garage?

_____

END