KABOJJA JUNIOR SCHOOL

P. 7 Mot I Examination, 2025

Basic Science and Health Education

Time allowed: 2 hours and 15 minutes

INDEX NUMBER									

NAME: _____

Signature: _____

School _____

District _____

EXAMINER'S USE ONLY

A	
B	
TOTAL	

Read the following instructions carefully:

1. **The paper is made up of section A and B.**
2. **Section A has 40 short answer questions (40 marks).**
3. **Section B has 15 questions (60 answers).**
4. **Answer ALL questions. All answers to both section A and B must be written in the spaces provided.**
5. **All answers must be written in blue ink.**
6. **Any handwriting that cannot easily be read will lead to loss of marks.**
7. **Unnecessary alteration of work may lead to loss of marks.**
8. **Do not write in the box marked "Examiner's use only".**

PARENT'S COMMENT	SIGNATURE

SECTION A

1. Name the season suitable for planting crops.

_____

2. Apart from promoting body growth, give any other value of proteins in the body.

_____

3. Give one importance of toothpaste when brushing our teeth.

_____

4. How does covering food help in controlling diarrhoea?

_____

5. Why is a stone considered to be a solid state of matter?

_____

6. A pupil burnt a piece of paper to ash, why couldn't this pupil get back the piece of paper from the ash?

_____

The diagram below is of a sickle. Use it to answer questions 7 and 8.

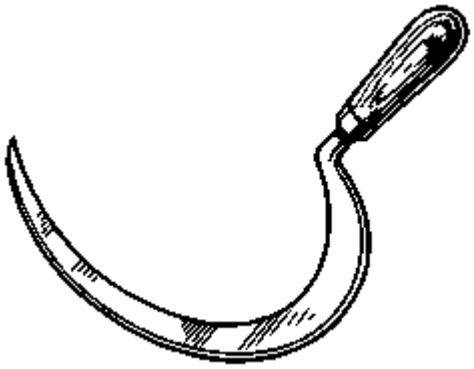

7. What farming practice requires the use of the above tool?

_____

8. Give one way how a farmer can take care of the tool above.

_____

9. How is medicine taken through the mouth able to reach a wound on ones leg?

_____

10. Give the function of the saliva during food digestion.

_____

11. State the importance of a micropyle during seed germination.

_____

12. Write down one way people store sound.

_____

13. Give one example of a natural magnet.

_____

14. Mention one way renewable resources can be replaced when they are exhausted.

_____

The diagram below is of a vertebrate. Use it to answer question 16 and 17.

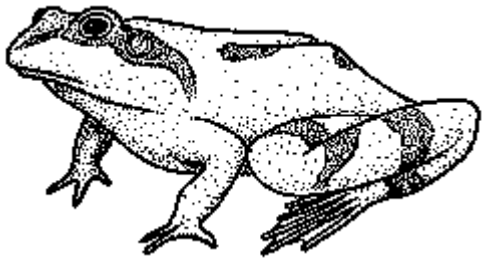

15. Under what group of vertebrates is the animal in the picture above?

_____

16. State one way the animal in the diagram above is similar to birds.

_____

17. What process enables the water in the saucepan to boil?

_____

18. Why is the displacement method the best in finding the volume of a stone?

_____

19. How does crop rotation control pests?

_____

20. State one disadvantage of building a rabbit hutch at the ground level.

_____

21. Give the process by which humus is formed from dead plants and animals.

_____

22. Mention the cause of short circuits in electricity.

_____

23. Give one secondary sex characteristic that occurs only in female adolescents.

_____

24. How is a maize plant different from a fern in terms of reproduction?

_____

25. State one way transmission of heat energy is different from that of sound.

_____

26. Which part of a ferilized egg develops into a chick?

_____

27. Give one method that can be used to conserve magnets.

_____

The diagram below is of a tsetsefly. Use it to answer questions 28 and 29.

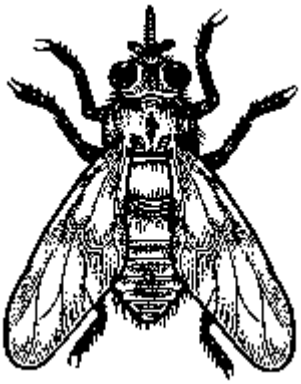

28. What disease is spread by the above vector to man?

_____

29. Give one way of controlling tsetseflies in our environment.

_____

30. What happens to the diaphragm during breathing in?

_____

31. Give any one part of a lever.

_____

32. Name the type of joint that enables our heads to nod.

_____

33. State any one natural change that leads to environmental degradation.

_____

34. Give one danger of setting a bee hive near a school.

_____

35. State one way pests affect crops in the garden.

_____

36. Give a reason why a fuse is different from a switch in terms of function.

_____

37. How is yeast different from other fungi in terms of reproduction?

_____

38. Give one way the circulatory system can be kept in a good healthy condition.

_____

39. State any one life skill that can help an adolescent to avoid alcoholism.

_____

40. How does the sweeping of a compound help to maintain sanitation in a home.

_____

Section B

41(a) State one way wind is beneficial:

(i) in crop growing

_____

(ii) in generation of electricity

_____

(b) State one danger of wind in the environment.

_____

(c) How do trees around a garden protect the crops against the wind?

_____

42. Match items in table A to those in table B correctly.

A	B
dustbin	Used for personal hygiene
houseflies	Problem faced from poor disporsal of rubbish
diseases	Found in rubbish pits
exercises	Good way of disporsing rubbish
(a) dustbin	
(b) houseflies	
(c) diseases	
(d) exercises	

43(a) Name the blood cell destroyed by plasmodia.

_____

(b) How can we increase the volume of blood in the body?

_____

(c) Give the function of the blood cells below:

(i) platelets

_____

(ii) white blood cells

_____

44(a) Give two characteristics of Reptiles.

(i) _____

(ii) _____

(b) State one way reptiles:

(i) are similar to birds.

_____

(ii) are different from birds.

_____

45(a) Why is mercury used in a clinical thermometer?

_____

(b) How is a kink useful in a clinical thermometer?

_____

(c) How is a clinical thermometer reset after use?

_____

(d) State the difference between heat and temperature.

_____

46(a) Name one skeletal disease controlled by vaccination.

_____

(b) Give one sign of a compound fracture in a victim of an accident.

_____

(c) Apart from a stretcher, give one way of carrying an accident victim.

_____

(d) Mention one possible cause of fractures.

_____

47(a)Why are animals regarded as renewable resources?

_____

(b) State one way we can use animals to solve our daily needs.

_____

(c) Mention one example of a non-renewable resource.

_____

(d) Give one cause of extinction of animals in our environment.

_____

48. **The diagram below is of a latrine. Use it to answer questions about it.**

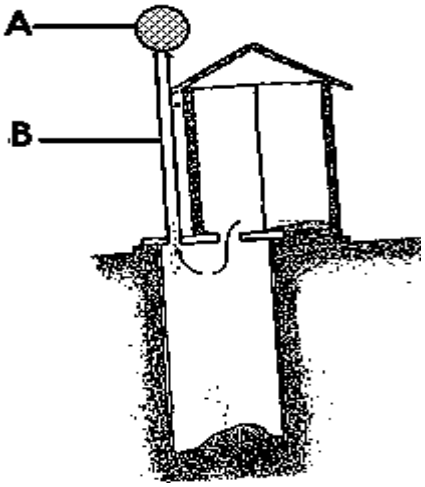

(a) Name part marked A.

_____

(b) Give the function of part marked B.

_____

(c) Why is it not necessary to cover the hole of such a latrine after use?

_____

(d) How does such a latrine help to control diarrhoea?

_____

49. **The table below shows the immunisation schedule. Fill in the missing information to complete the table.**

AGE	**VACCINE GIVEN**	**DISEASE**	**SITE**
0 week	_____	_____	mouth
9 months	Miseals vaccine	miseales	_____
_____	DPT vaccine	Tetanus	Left upper arm

50(a)Mention one way people get infected with HIV.

_____

(b) Give one way HIV affects the circulatory system.

_____

(c) How can married couples protect themselves from HIV infection?

_____

(d) State one way AIDS affects the community.

_____

51(a)Give one agent of seed disposal.

_____

(b) Give one characteristic of the following:

(i) sacculent fruits

_____

(ii) berries

_____

(c) How is seed disposal important in the environmet?

_____

52. **The diagram below is of a musical instrument. Use it to answer questions about it.**

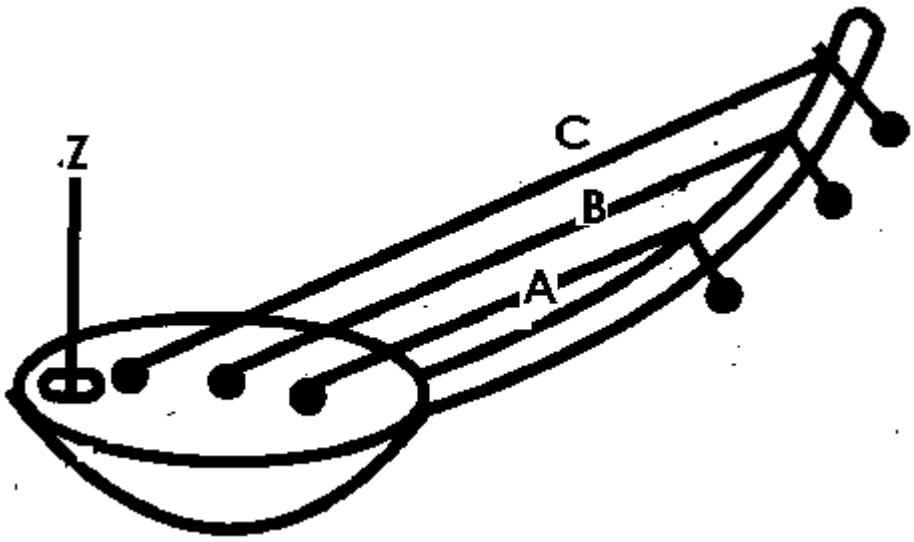

(a) How does the above instrument produce sound?

_____

(b) Which of the strings A, B and C produces sound of the highest pitch?

_____

(c) Give the way the pitch of sound produced by this instrument can be changed.

_____

(d) State the function of part labeled Z .

_____

53(a)Name the method used by poultry farmers to keep birds on a large scale in urban areas.

_____

(b) Why do poultry farmers in rural areas commonly use free range method?

_____

(c) How does poultry farming benefit a crop farmer?

_____

(d) Give one cause of poultry vices.

_____

54. **The diagram below is of a respiratory organ. Use it to answer questions about it.**

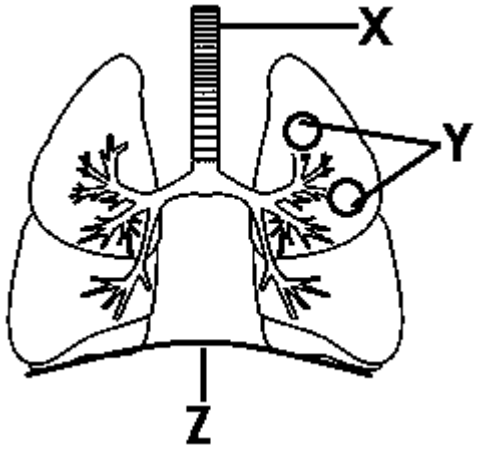

(a) Name part marked Z.

_____

(b) Give the function of part marked X.

_____

(c) How is part Y adapted to its function?

_____

(d) State one bacterial disease that attacks the organ above.

_____

55(a) Give one principle of PHC.

_____

(b) State one role carried out by an individual to promote PHC.

_____

(c) What element of PHC is practices to control deficiency diseases?

_____

(d) Why is PHC called an Essential Health Care?

_____